9/9 100%

Name _____

PHYSICAL FEATURES RIDDLES ASSESSMENT

Listen to each riddle. Write the name or sketch a picture of the landform or body of water named in the riddle.

1. 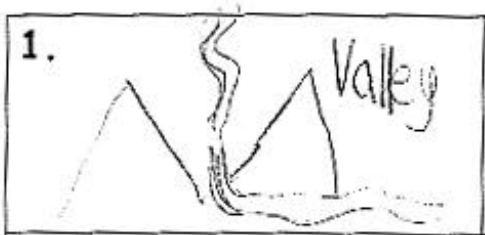	6. Pluto
2. Ocean	7. 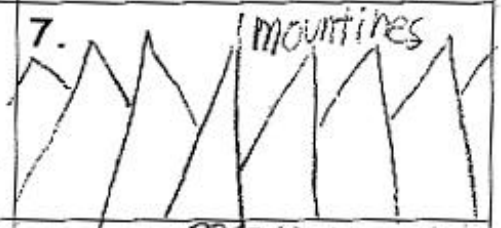
3. Plain 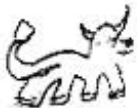	8. 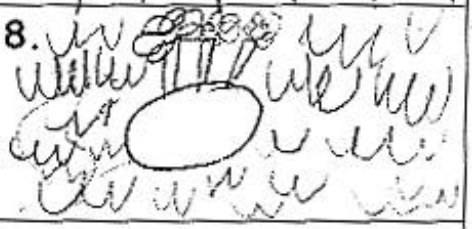
4. 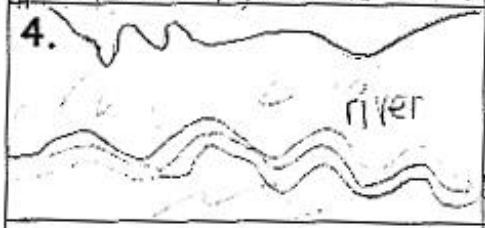	9. Lake
5. 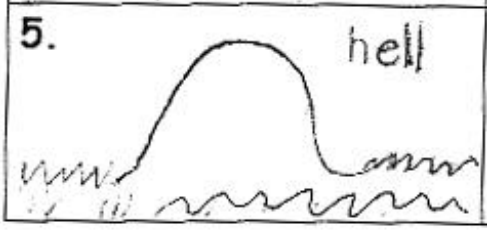	

plateau

island

hill