STREAM TABLE MAP NAME_____

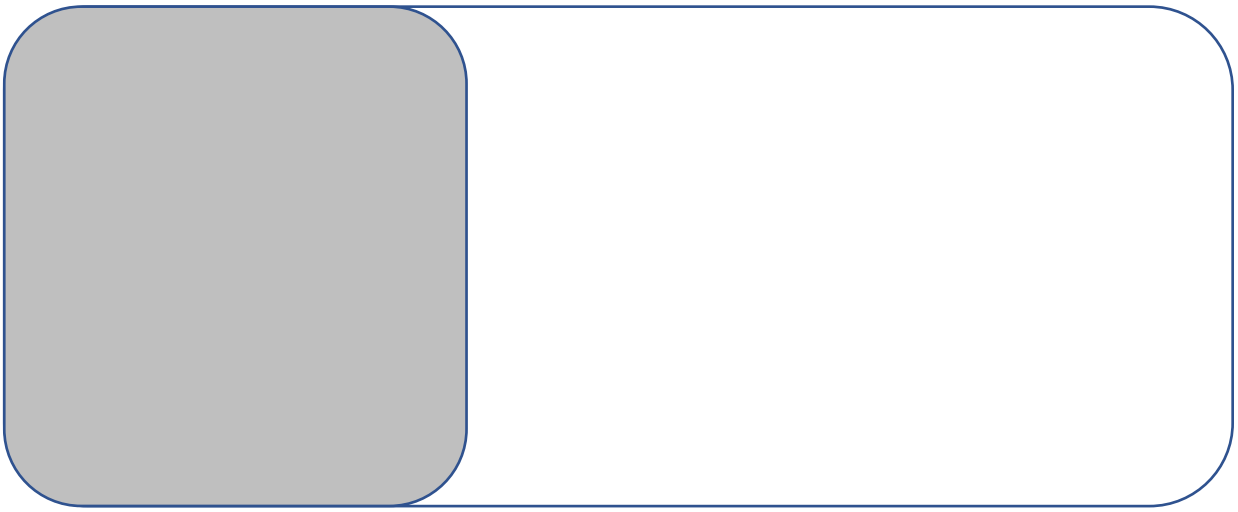

This is an investigation of _____

_____20 cm_____

Key	
	sand/diatomaceous earth mixture
	sand
	diatomaceous earth

Important Events

ARIZONA GEOGRAPHIC ALLIANCE